Subtraction to 5

MATH MONKS

Cross out the required number of shapes and subtract.

1 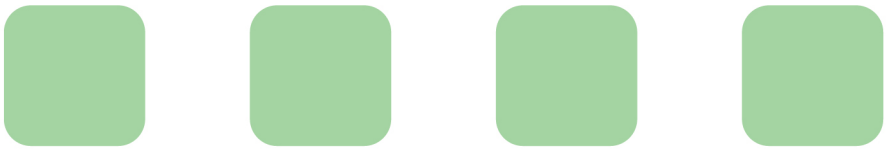

4 - 3 = ____

2 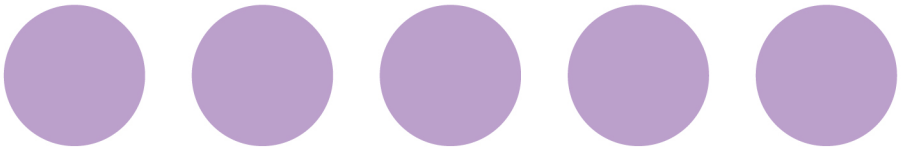

5 - 2 = ____

3 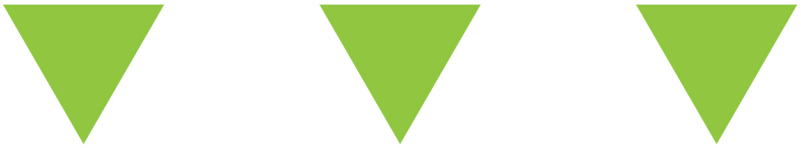

3 - 1 = ____

4 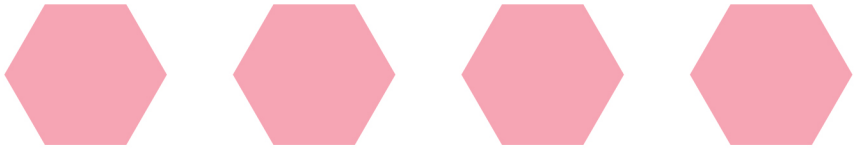

4 - 2 = ____

5 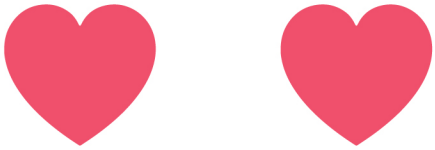

2 - 1 = ____

6 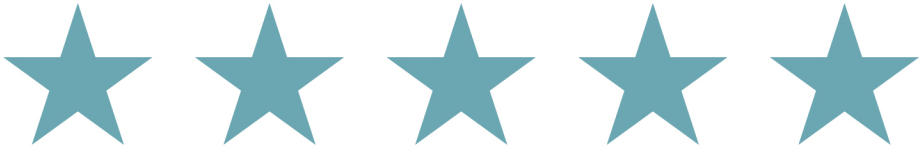

5 - 4 = ____

Subtraction to 5

MATH MONKS

Answers

1. 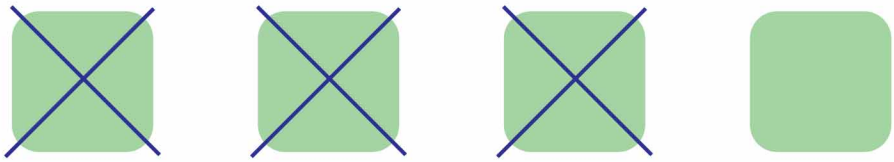

   4 - 3 = 1

2. 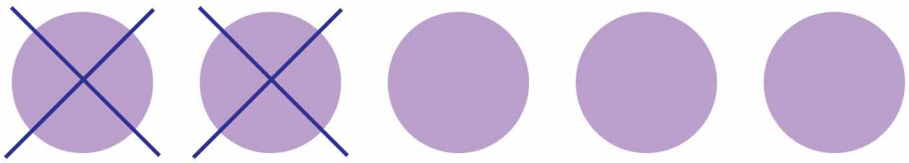

   5 - 2 = 3

3. 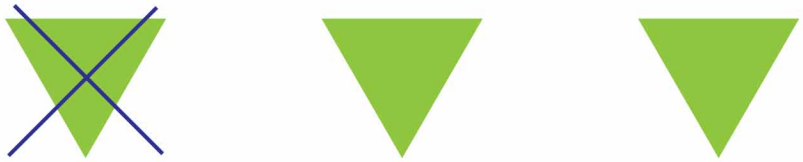

   3 - 1 = 2

4. 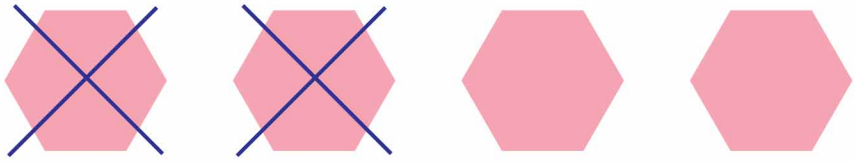

   4 - 2 = 2

5. 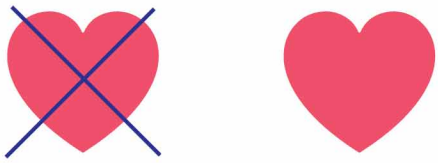

   2 - 1 = 1

6. 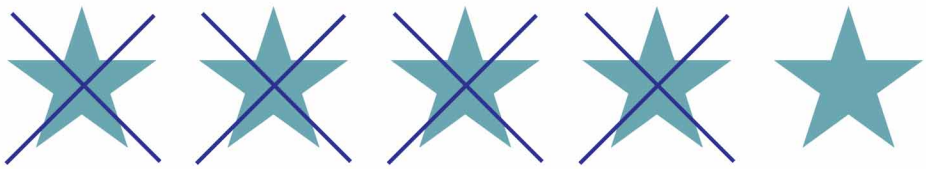

   5 - 4 = 1