Finding Percent Using Bar Model

MATH MONKS

Use the bar model to work out the given percentages.

1) What is 30% of 60? _____

2) What is 20% of 100? _____

3) What is 40% of 400? _____

4) What is 10% of 600? _____

5) What is 20% of 200? _____

6) What is 10% of 400? _____

Finding Percent Using Bar Model

MATH MONKS

Answers

1)

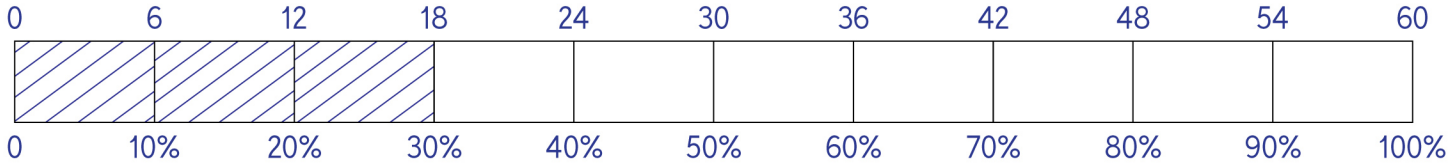

What is 30% of 60? 18

2)

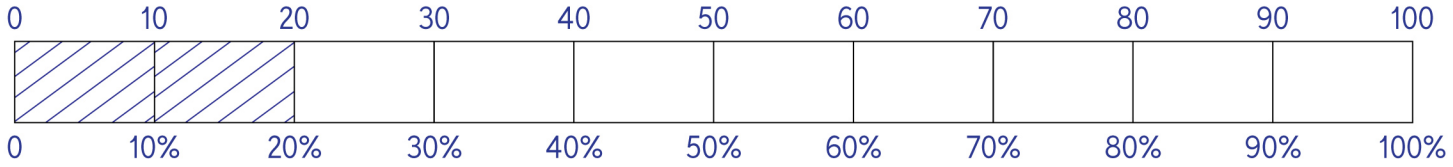

What is 20% of 100? 20

3)

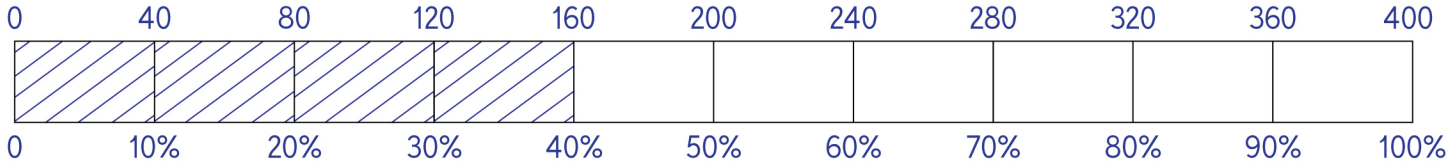

What is 40% of 400? 160

4)

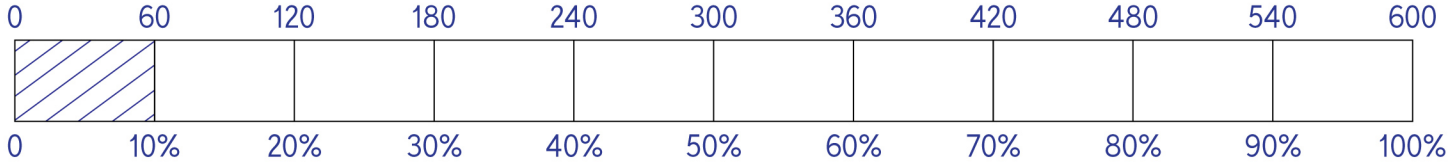

What is 10% of 600? 60

5)

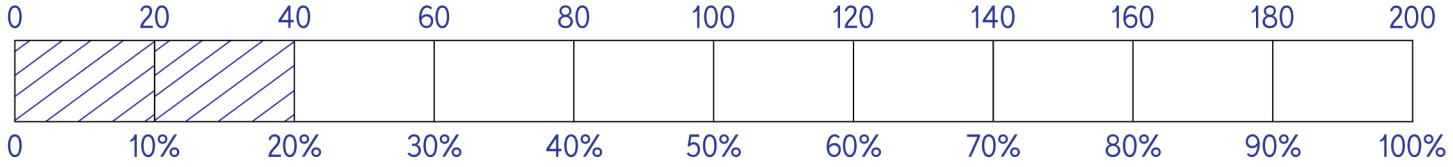

What is 20% of 200? 40

6)

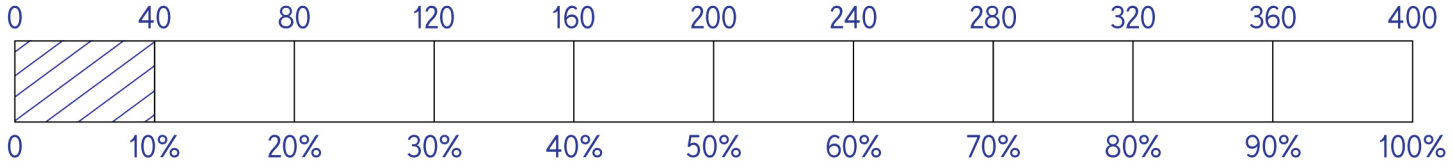

What is 10% of 400? 40