Measure the Items

MATH MONKS

a

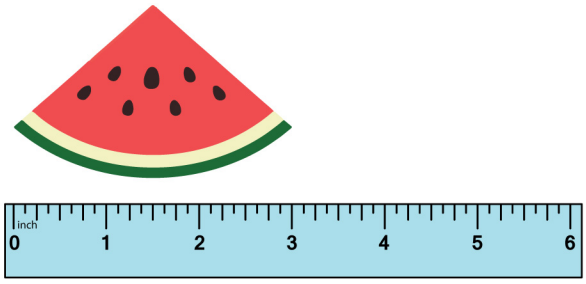

_____ in

b

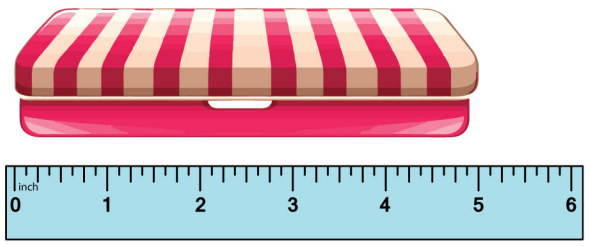

_____ in

c

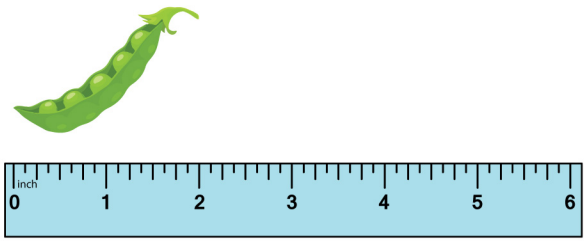

_____ in

d

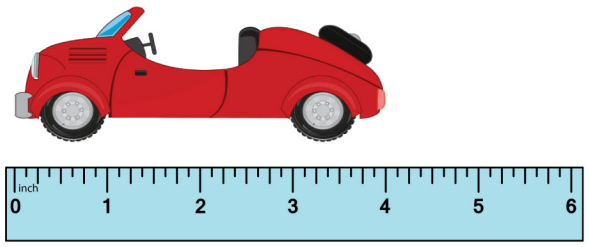

_____ in

e

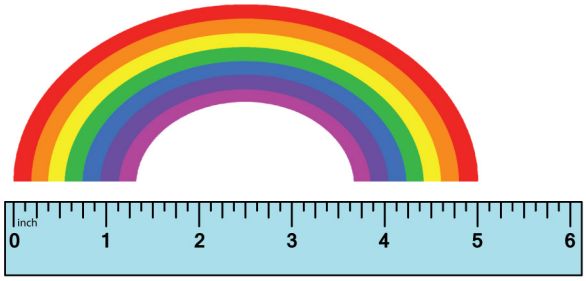

_____ in

f

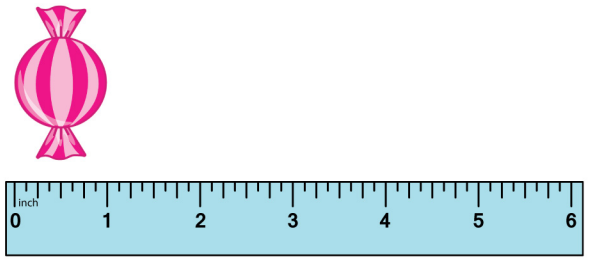

_____ in

g

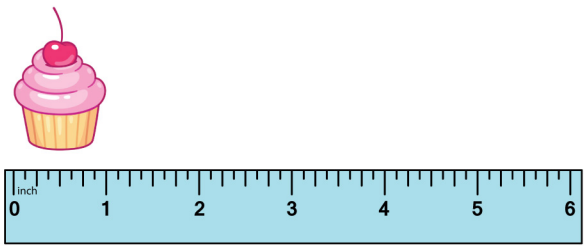

_____ in

h

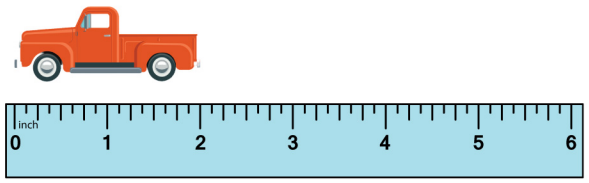

_____ in

i

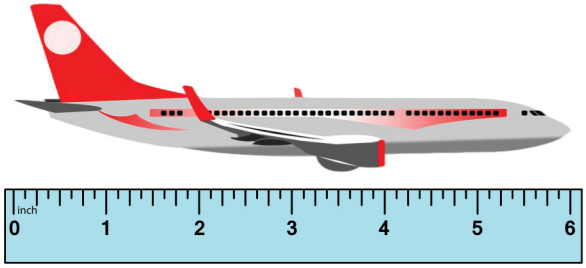

_____ in

j

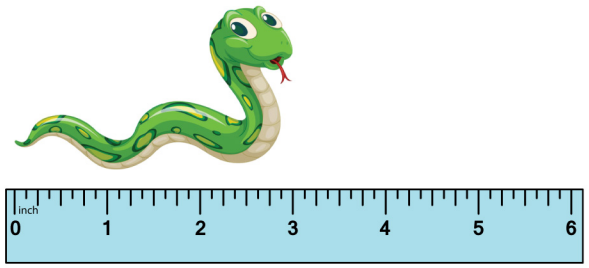

_____ in

Measure the Items

Answers

a

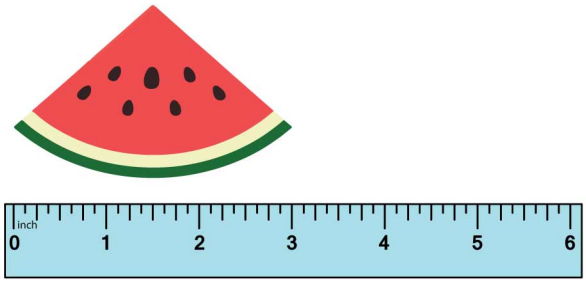

3 in

b

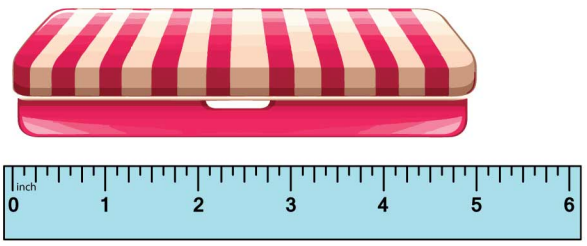

5 in

c

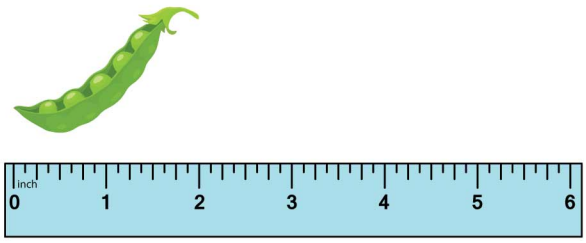

2 in

d

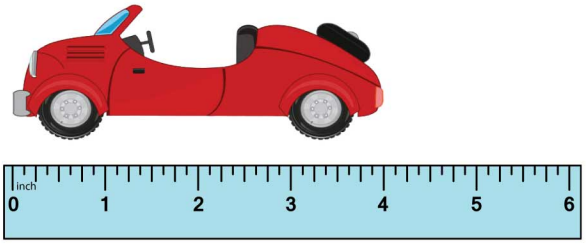

4 in

e

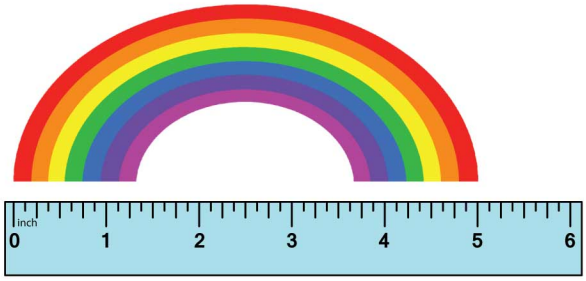

5 in

f

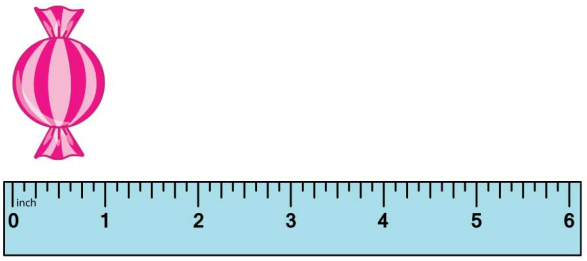

1 in

g

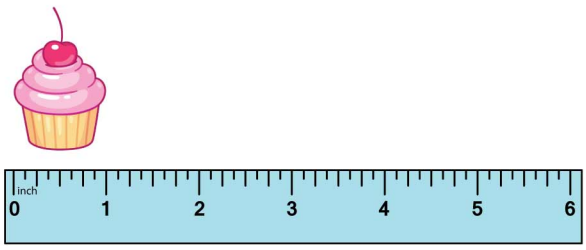

1 in

h

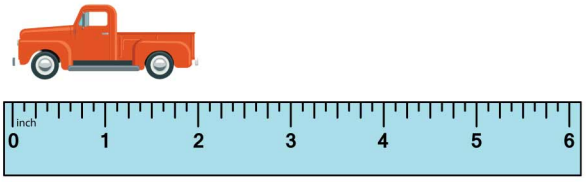

2 in

i

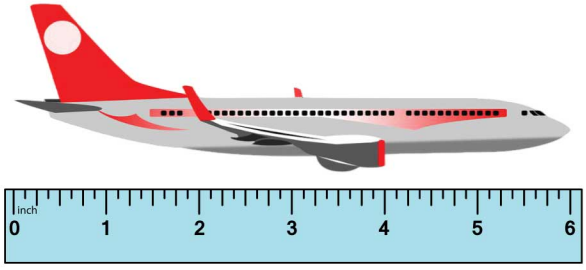

6 in

j

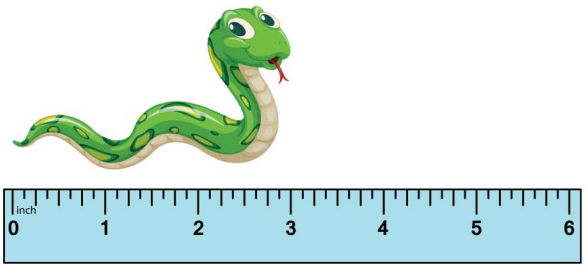

3 in