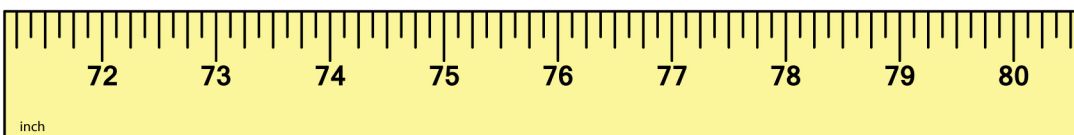
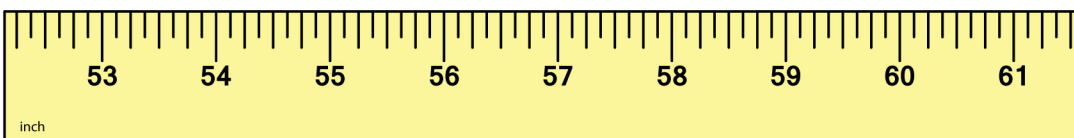
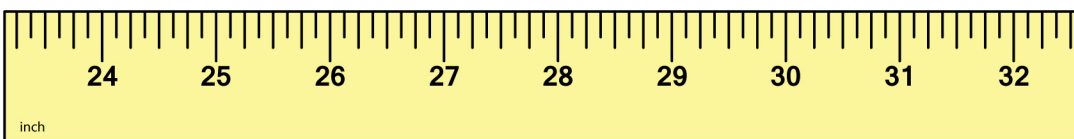








Measuring Worksheet

Measure the length of the bar and fill it in the box.




Measuring Worksheet


Answers




$54\frac{7}{8}$ in




$82\frac{5}{8}$ in




$67\frac{5}{8}$ in



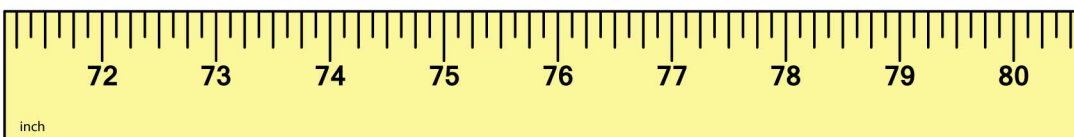
$44\frac{1}{2}$ in



$28\frac{1}{2}$ in



$57\frac{1}{8}$ in



$74\frac{1}{2}$ in