Measurement with a Reading Tape

MATH MONKS

Find the length of each object in inches.

a. 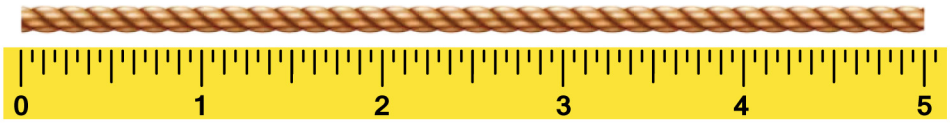

☐ inches

b. 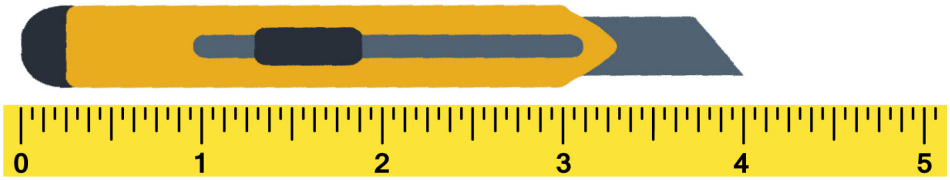

☐ inches

c. 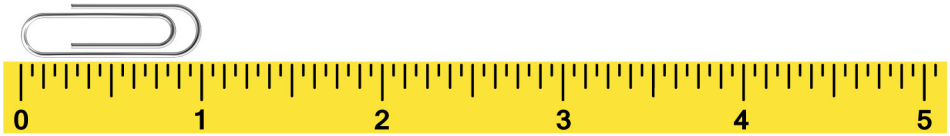

☐ inches

d. 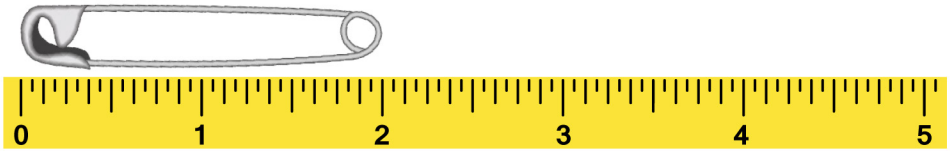

☐ inches

e. 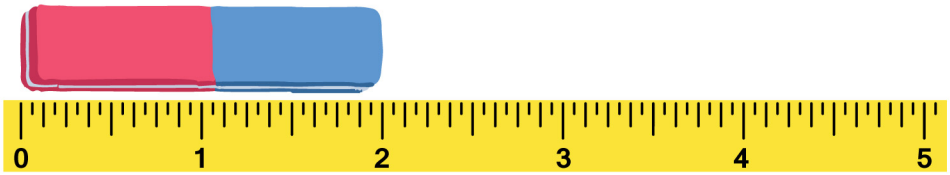

☐ inches

f. 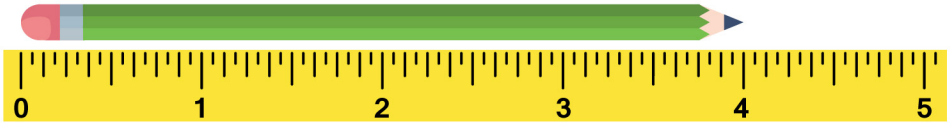

☐ inches

g. 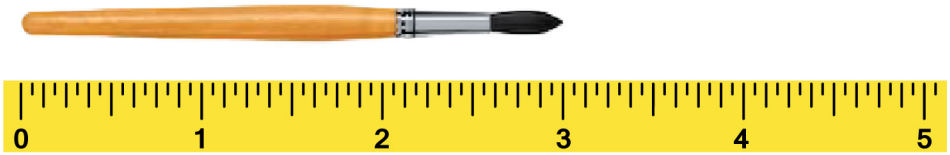

☐ inches

h. 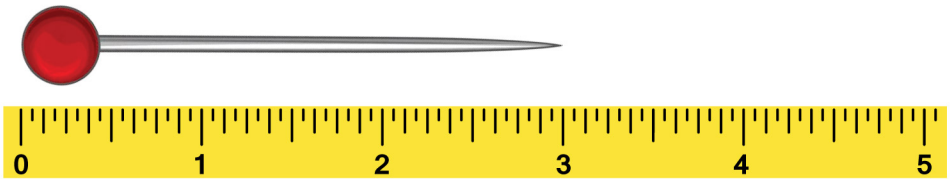

☐ inches

i. 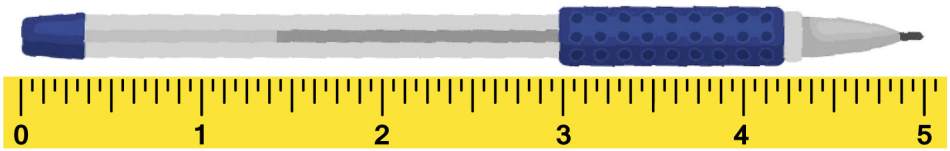

☐ inches

Measurement with a Reading Tape

MATH MONKS

Answers

a. 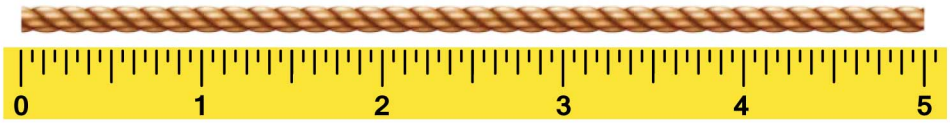

5 inches

b. 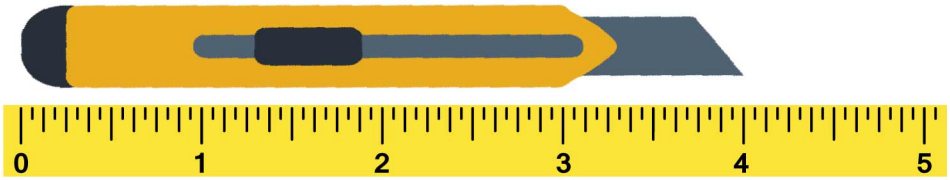

4 inches

c. 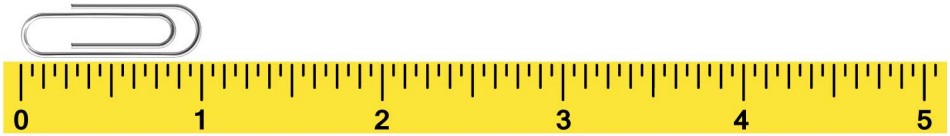

1 inches

d. 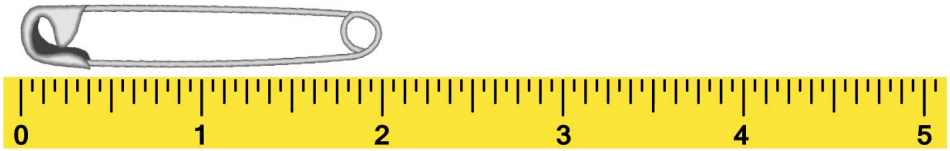

2 inches

e. 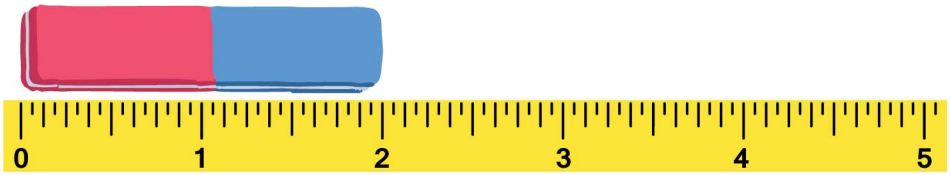

2 inches

f. 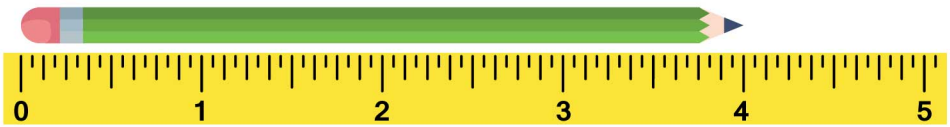

4 inches

g. 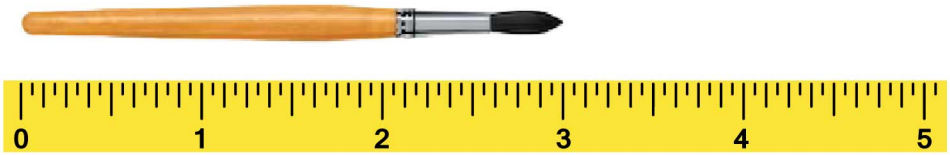

3 inches

h. 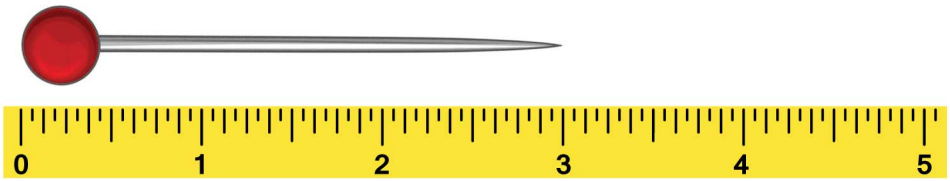

3 inches

i. 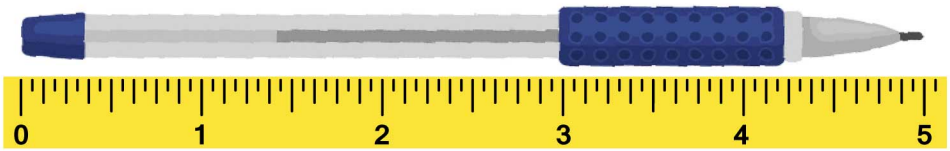

5 inches