


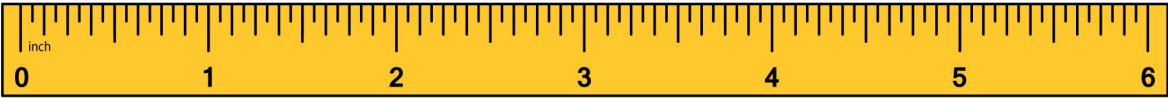






Measurements with a Reading Tape



Measure the length of each pencil in inches.



1. 
 inches



2. 
 inches


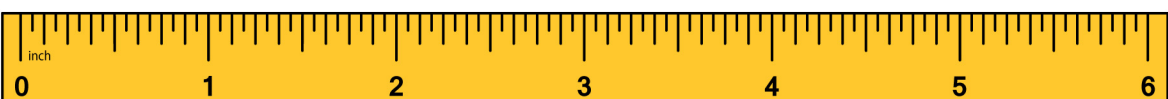
3. 
 inches


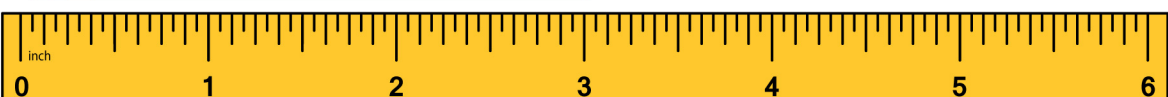
4. 
 inches

5. 
 inches

6. 
 inches

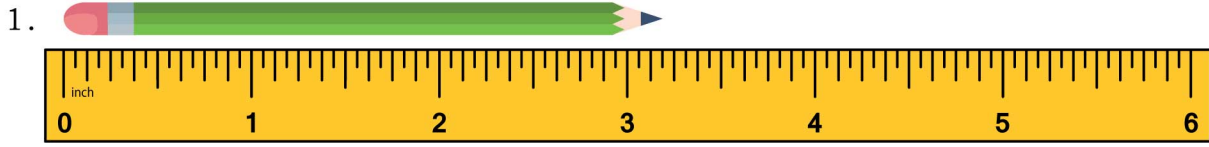
7. 
 inches

8. 
 inches


9. 
 inches

Measurements with a Reading Tape


Answers



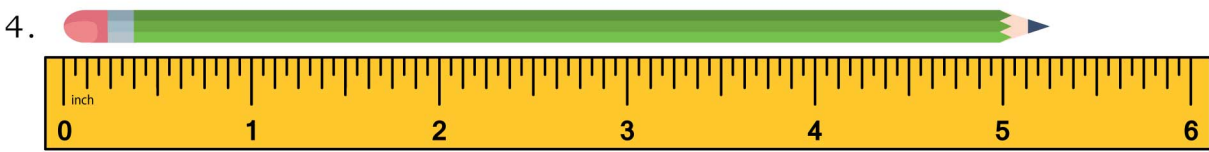
$3\frac{3}{16}$
inches



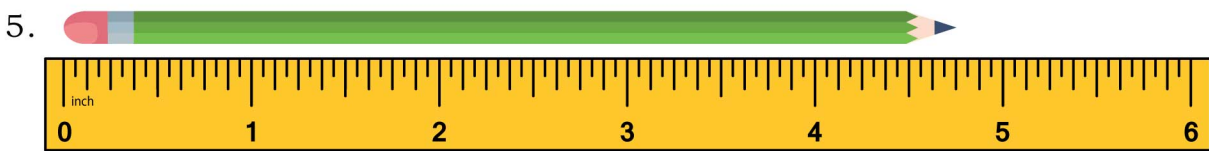
$4\frac{1}{4}$
inches



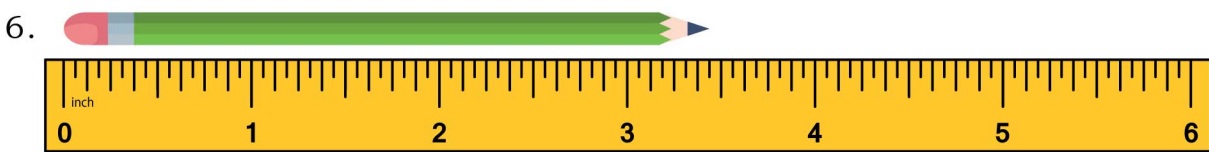
$2\frac{11}{16}$
inches



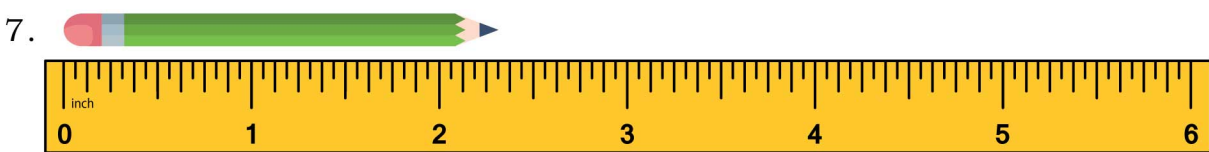
$5\frac{1}{4}$
inches



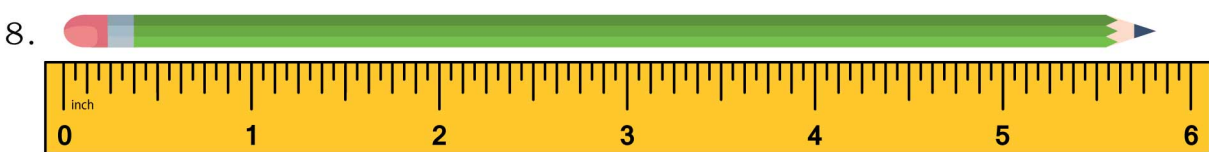
$4\frac{3}{4}$
inches




$3\frac{7}{16}$
inches



$2\frac{5}{16}$
inches



$5\frac{13}{16}$
inches



$3\frac{1}{4}$
inches