Name: _____

Date: _____ Score: _____

MATH MONKS

Tape Measure

Measure the length in inches and write down your readings.

① 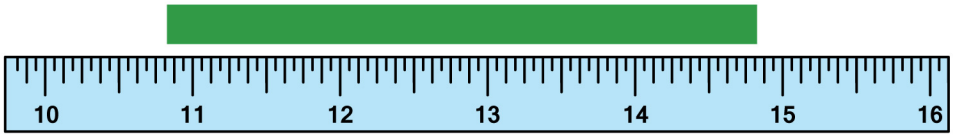

_____ inches

② 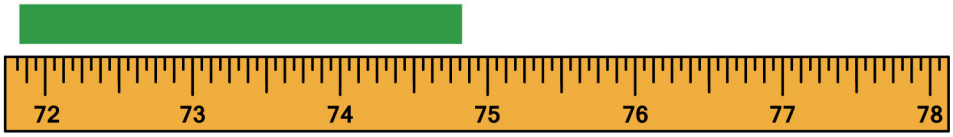

_____ inches

③ 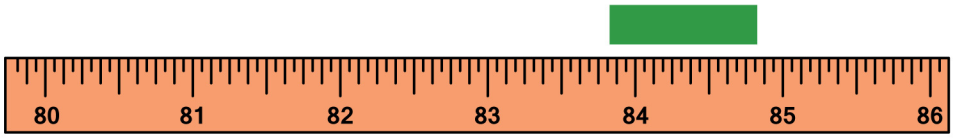

_____ inches

④ 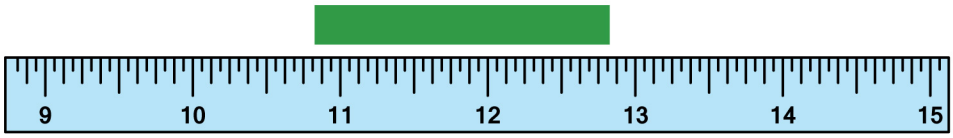

_____ inches

⑤ 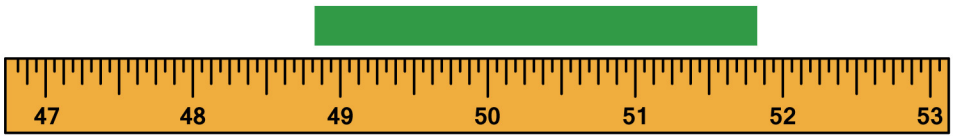

_____ inches

⑥ 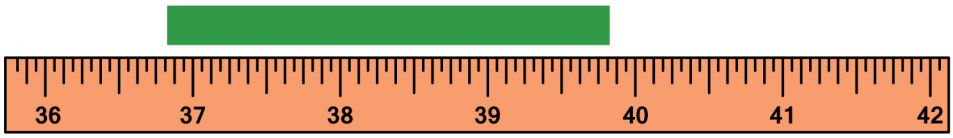

_____ inches

⑦ 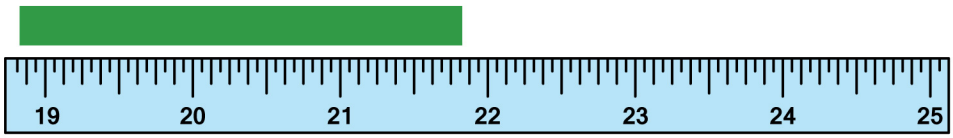

_____ inches

⑧ 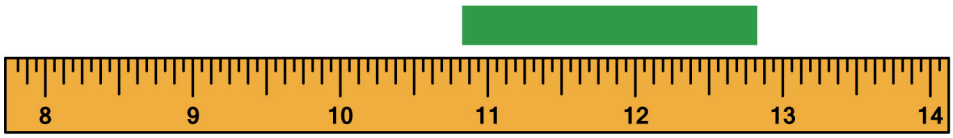

_____ inches

⑨ 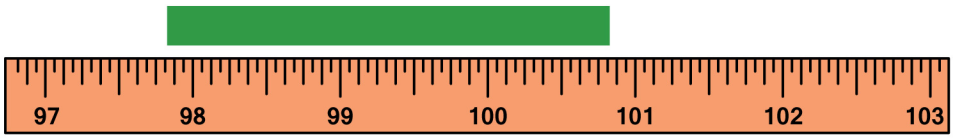

_____ inches

⑩ 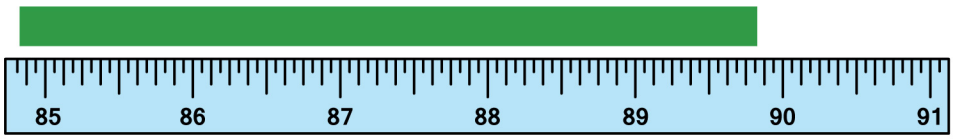

_____ inches

Name: _____

Date: _____ Score: _____

MATH MONKS

Tape Measure

Answers

① 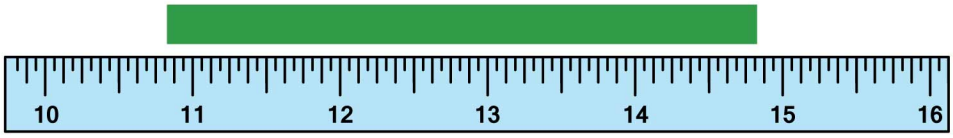

4 inches

② 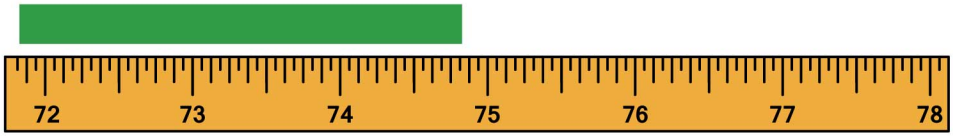

3 inches

③ 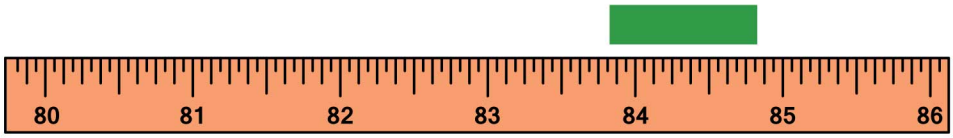

1 inches

④ 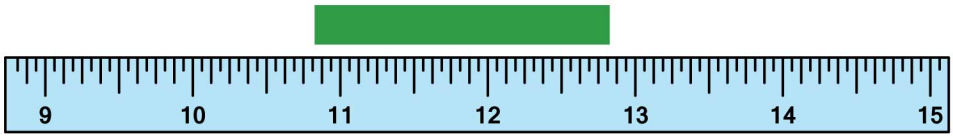

2 inches

⑤ 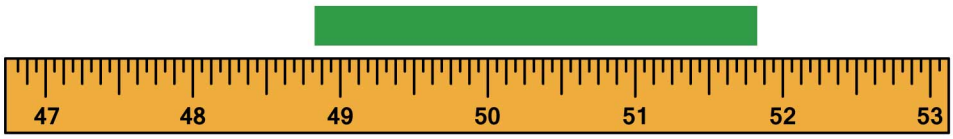

3 inches

⑥ 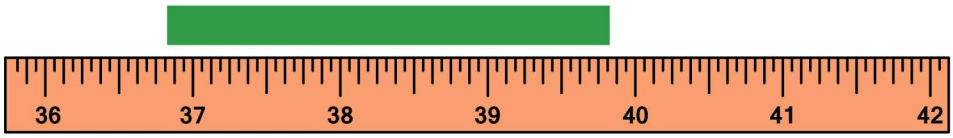

3 inches

⑦ 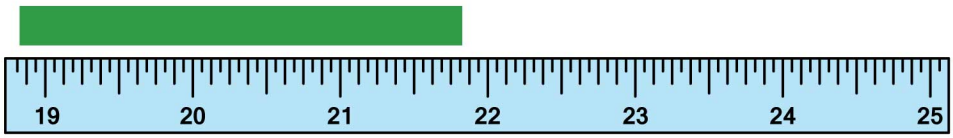

3 inches

⑧ 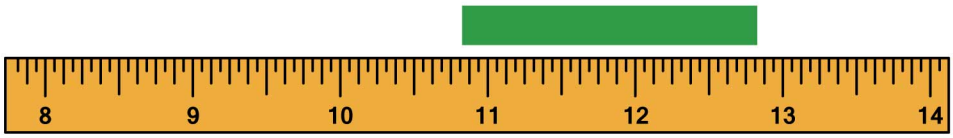

2 inches

⑨ 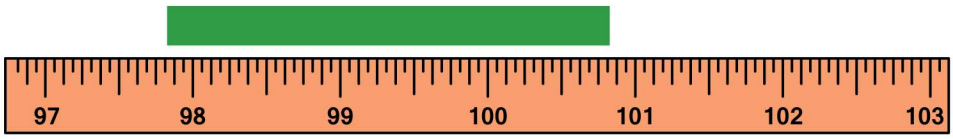

3 inches

⑩ 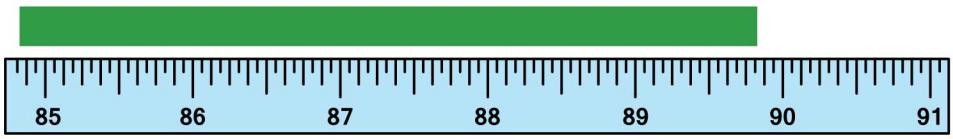

5 inches