Graphing Quadratic Equations Practice Worksheet

MATH MONKS

Graph each quadratic function.

a)

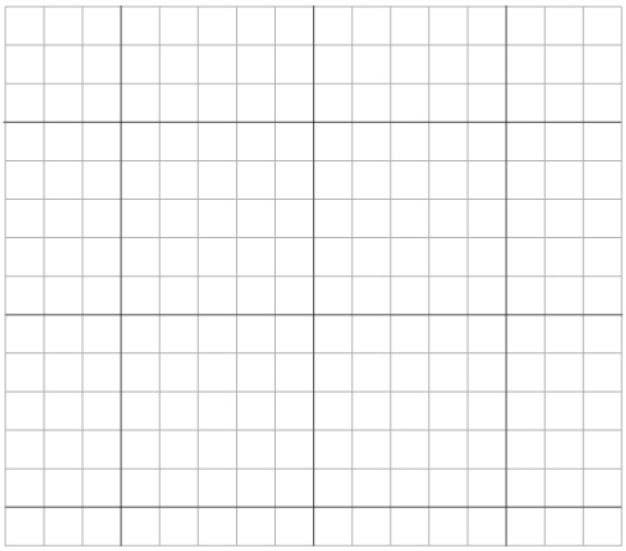

$y = 2x^2 + 4x + 1$

b)

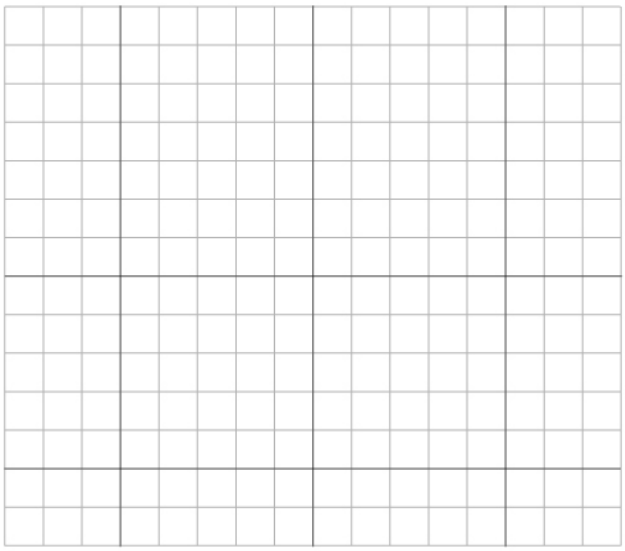

$y = x^2 + 2x - 8$

c)

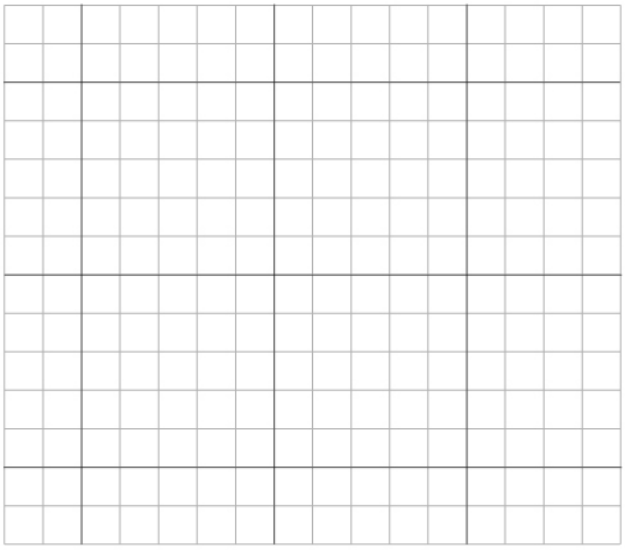

$y = (x - 4)^2 + 1$

d)

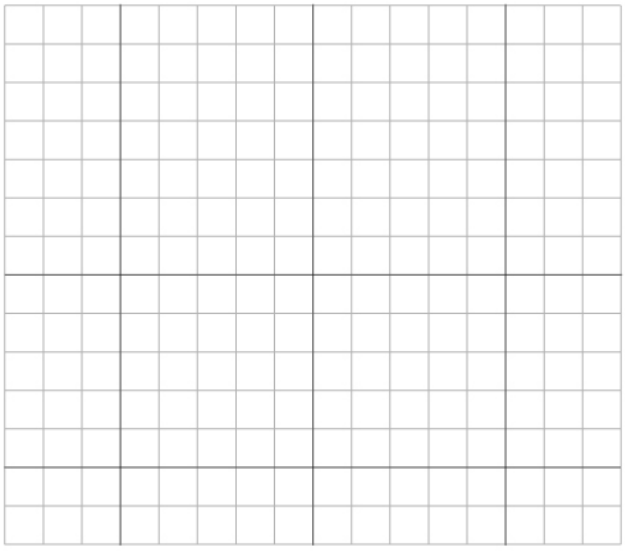

$y = (x + 2)^2 - 8$

e)

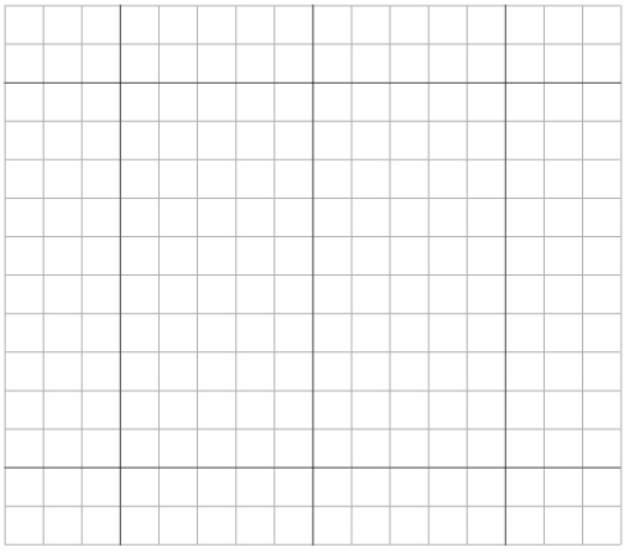

$y = (x + 2)(x - 3)$

f)

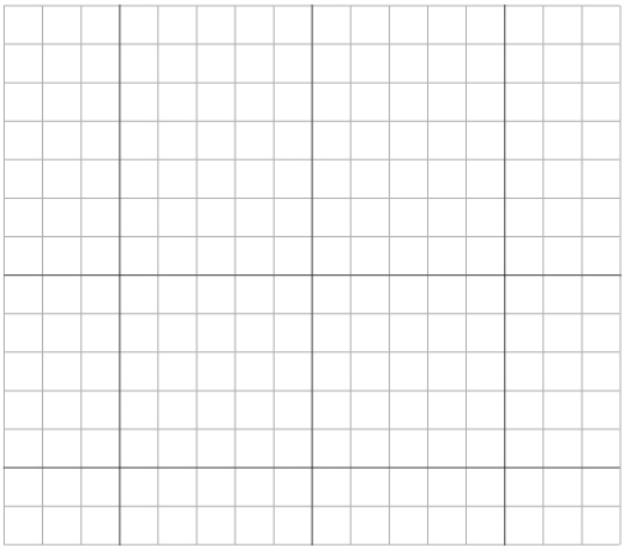

Graphing Quadratic Equations Practice Worksheet

$y = 2(x - 4)(x + 2)$

MATH MONKS

Answers

a)

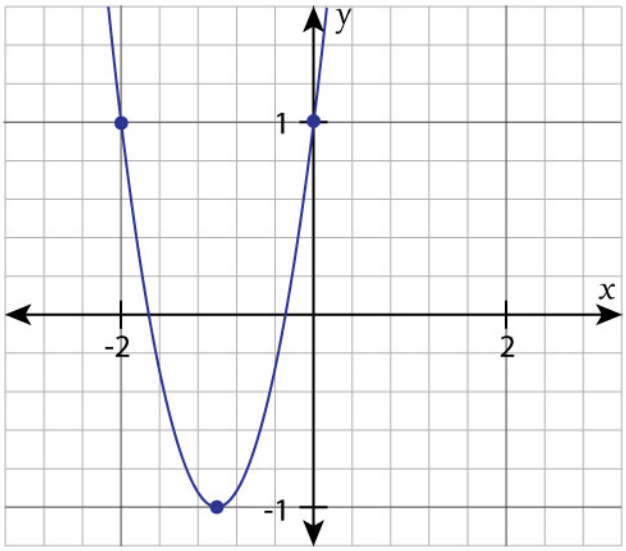

$y = 2x^2 + 4x + 1$

b)

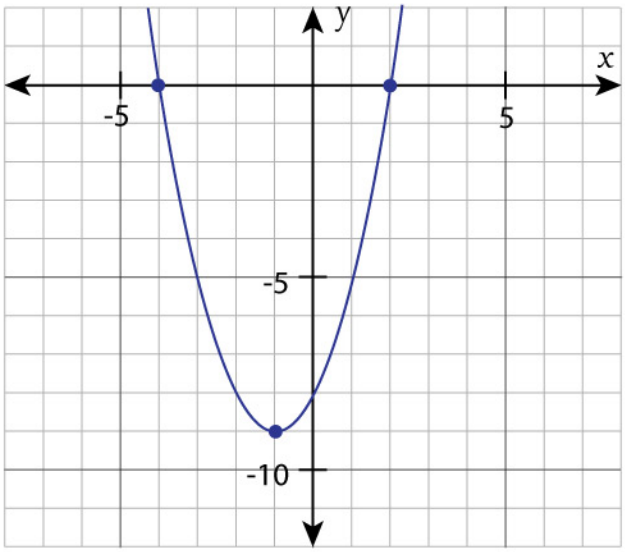

$y = x^2 + 2x - 8$

c)

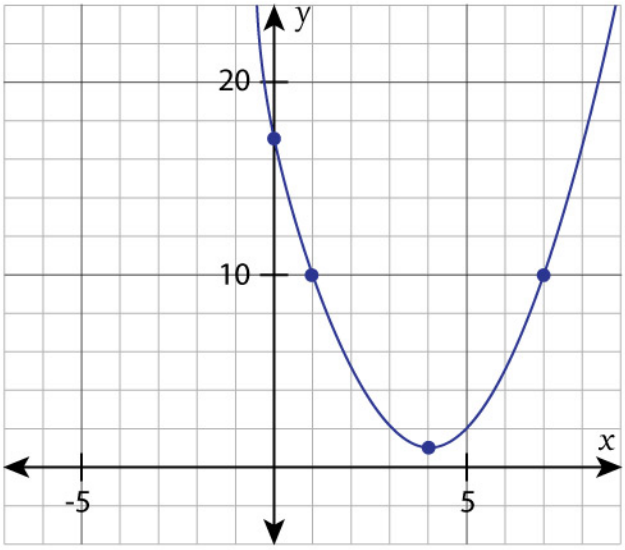

$y = (x - 4)^2 + 1$

d)

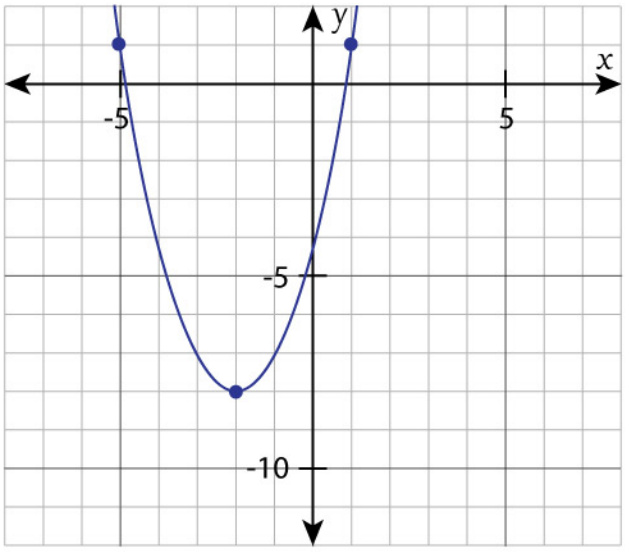

$y = (x + 2)^2 - 8$

e)

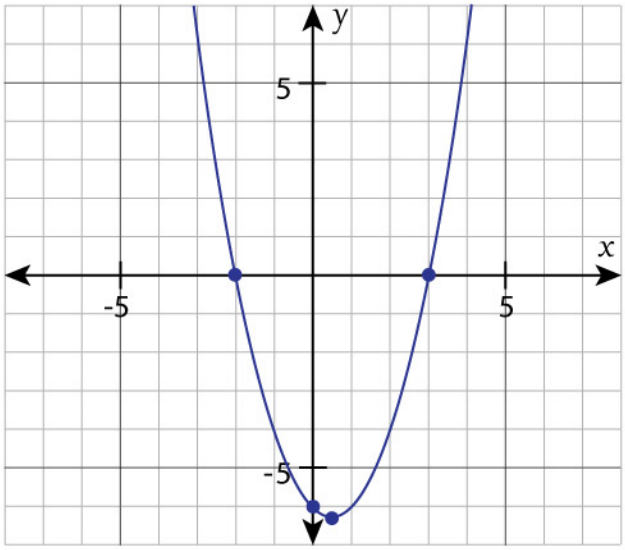

$y = (x + 2)(x - 3)$

f)

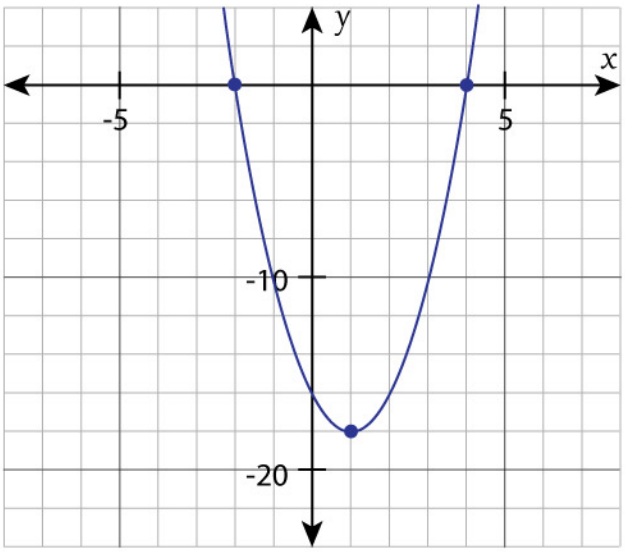

$y = 2(x - 4)(x + 2)$