Name: _____ Date: _____

MATH MONKS

Graphing Quadratic Functions

Sketch the graph of each function.

1.

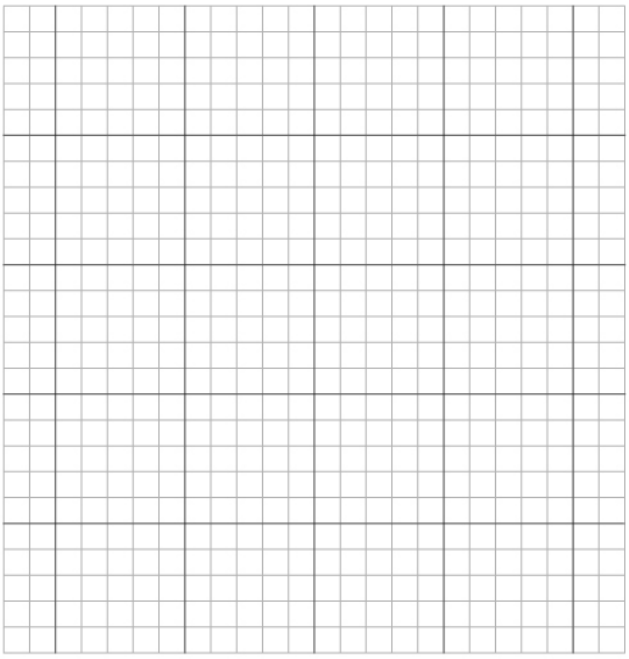

$y = -2x^2$

2.

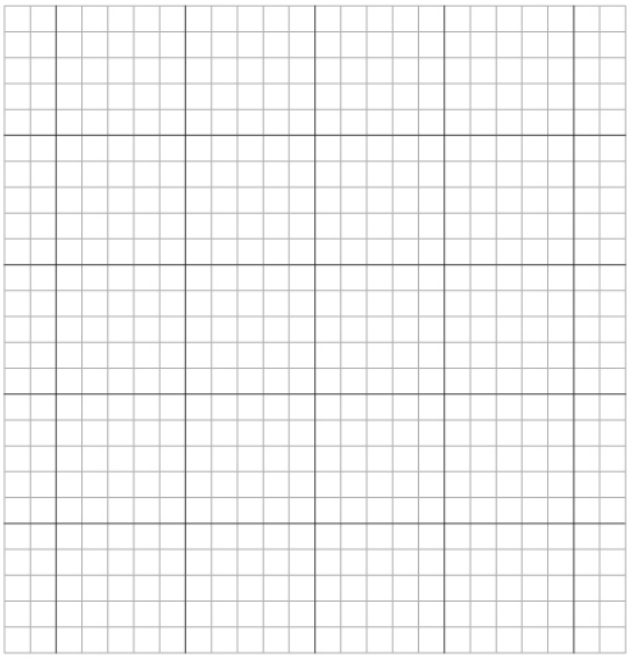

$y = x^2 - 8x + 13$

3.

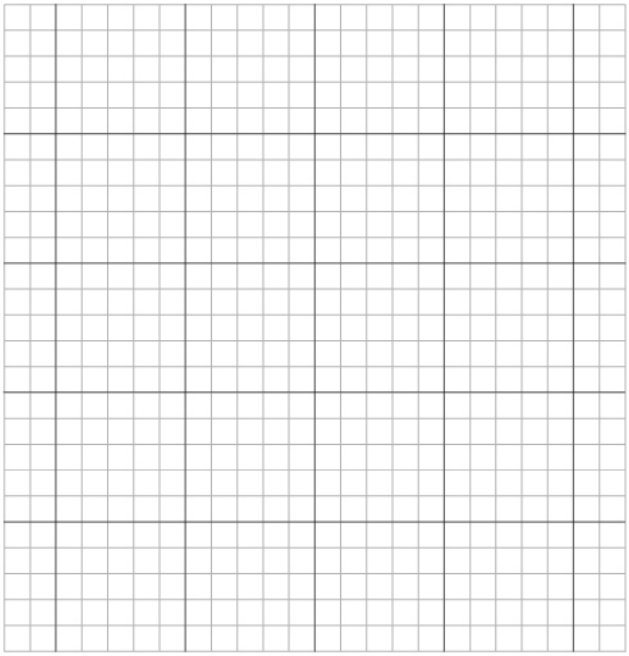

$y = x^2 - 2x - 1$

4.

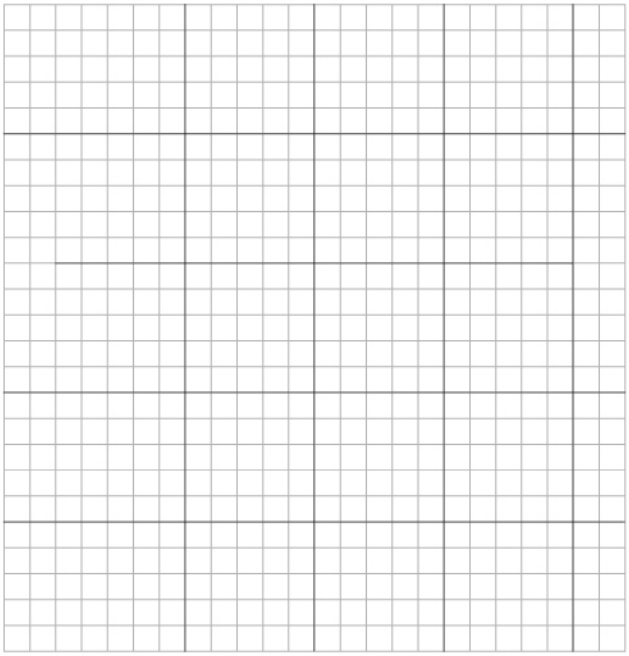

$y = -(x + 2)^2 + 2$

Name: _____ Date: _____

MATH MONKS

Graphing Quadratic Functions

Answers

1 $y = -2x^2$

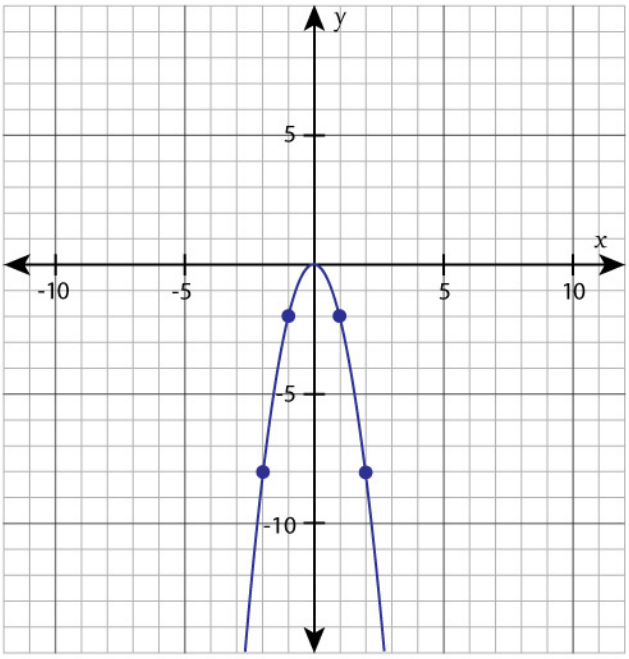

2 $y = x^2 - 8x + 13$

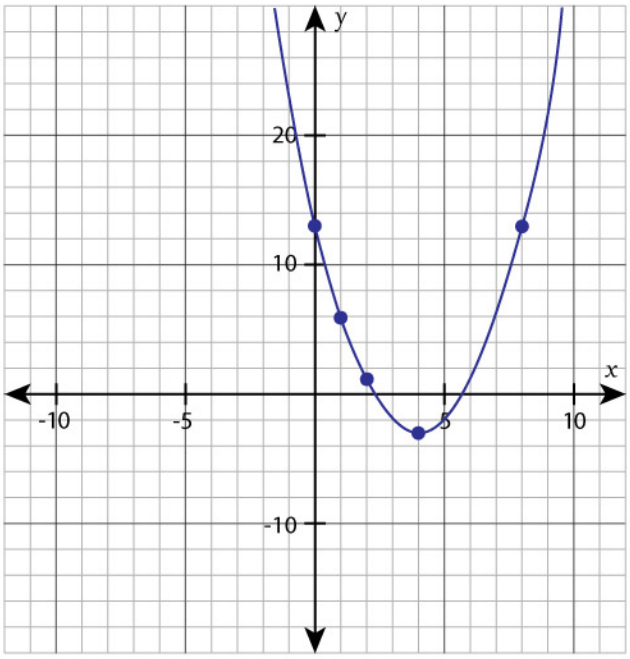

3 $y = x^2 - 2x - 1$

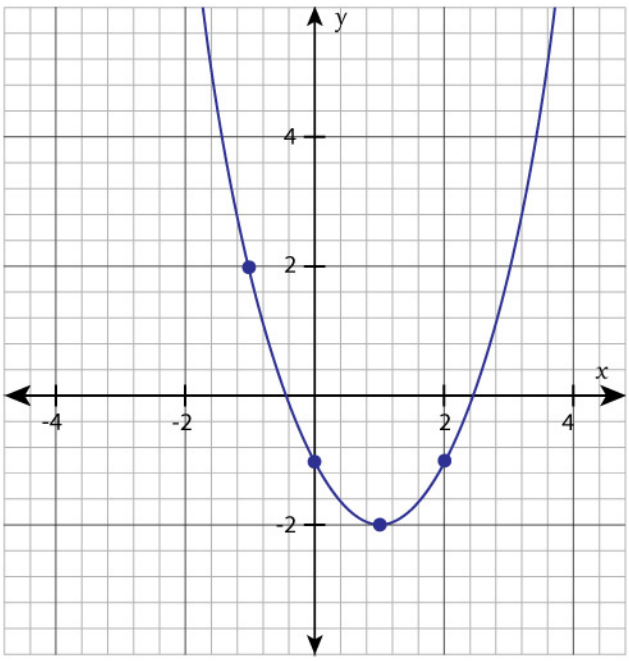

4 $y = -(x + 2)^2 + 2$

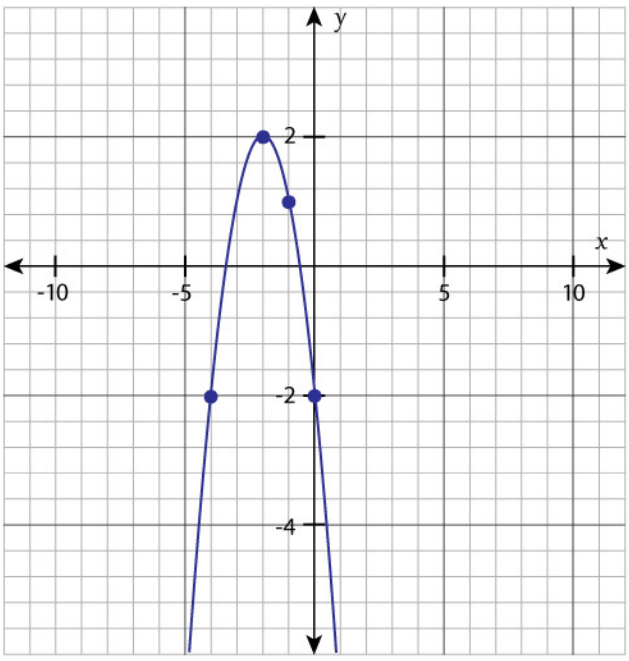